Subtraktion im ZR 20

Aufgaben mit Zehnerübergang

www.mathemonsterchen.de

18 – 9

www.mathemonsterchen.de

17 – 9

www.mathemonsterchen.de

17 – 8

www.mathemonsterchen.de

16 – 9

www.mathemonsterchen.de

16 – 8

www.mathemonsterchen.de

16 – 7

www.mathemonsterchen.de

15 – 9

www.mathemonsterchen.de

9

9 8

8 7

6 9

15 – 8

www.mathemonsterchen.de

15 – 7

www.mathemonsterchen.de

15 – 6

www.mathemonsterchen.de

14 – 9

www.mathemonsterchen.de

14 – 8

www.mathemonsterchen.de

14 – 7

www.mathemonsterchen.de

14 – 6

www.mathemonsterchen.de

14 – 5

www.mathemonsterchen.de

8 7

5 9

7 6

9 8

13 – 9

www.mathemonsterchen.de

13 – 8

www.mathemonsterchen.de

13 – 7

www.mathemonsterchen.de

13 – 6

www.mathemonsterchen.de

13 – 5

www.mathemonsterchen.de

13 – 4

www.mathemonsterchen.de

12 – 9

www.mathemonsterchen.de

12 – 8

www.mathemonsterchen.de

5 4

7 6

9 8

4 3

12 – 7

www.mathemonsterchen.de

12 – 6

www.mathemonsterchen.de

12 – 5

www.mathemonsterchen.de

12 – 4

www.mathemonsterchen.de

12 – 3

www.mathemonsterchen.de

11 – 9

www.mathemonsterchen.de

11 – 8

www.mathemonsterchen.de

11 – 7

www.mathemonsterchen.de

6

5

8

7

2

9

4

3

11 – 6

www.mathemonsterchen.de

11 – 5

www.mathemonsterchen.de

11 – 4

www.mathemonsterchen.de

11 – 3

www.mathemonsterchen.de

11 – 2

www.mathemonsterchen.de

www.mathemonsterchen.de

6

5

8

7

9