Addition im ZR 20

Aufgaben mit Zehnerübergang

www.mathemonsterchen.de

2 + 9

www.mathemonsterchen.de

3 + 8

www.mathemonsterchen.de

3 + 9

www.mathemonsterchen.de

4 + 7

www.mathemonsterchen.de

4 + 8

www.mathemonsterchen.de

4 + 9

www.mathemonsterchen.de

5 + 6

www.mathemonsterchen.de

11

12 11

12 11

11 13

5 + 7

www.mathemonsterchen.de

5 + 8

www.mathemonsterchen.de

5 + 9

www.mathemonsterchen.de

6 + 5

www.mathemonsterchen.de

6 + 6

www.mathemonsterchen.de

6 + 7

www.mathemonsterchen.de

6 + 8

www.mathemonsterchen.de

6 + 9

www.mathemonsterchen.de

13 12

11 14

13 12

15 14

7 + 4

www.mathemonsterchen.de

7 + 5

www.mathemonsterchen.de

7 + 6

www.mathemonsterchen.de

7 + 7

www.mathemonsterchen.de

7 + 8

www.mathemonsterchen.de

7 + 9

www.mathemonsterchen.de

8 + 3

www.mathemonsterchen.de

8 + 4

www.mathemonsterchen.de

12 11

14 13

16 15

12 11

8 + 5

www.mathemonsterchen.de

8 + 6

www.mathemonsterchen.de

8 + 7

www.mathemonsterchen.de

8 + 8

www.mathemonsterchen.de

8 + 9

www.mathemonsterchen.de

9 + 2

www.mathemonsterchen.de

9 + 3

www.mathemonsterchen.de

9 + 4

www.mathemonsterchen.de

14 13

16 15

11 17

13 12

9 + 5

www.mathemonsterchen.de

9 + 6

www.mathemonsterchen.de

9 + 7

www.mathemonsterchen.de

9 + 8

www.mathemonsterchen.de

9 + 9

www.mathemonsterchen.de

www.mathemonsterchen.de

www.mathemonsterchen.de

www.mathemonsterchen.de

15

14

17

16

18